EXAMPLE: Music Theory Basics Exam (Bachelor of Jazz)

KEY SIGNATURES

1. Add the given key signatures to the clef.

a)

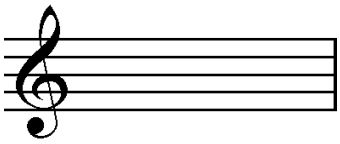

F major:

b)

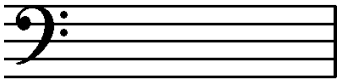

G# minor:

c)

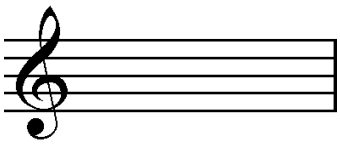

Eb major:

d)

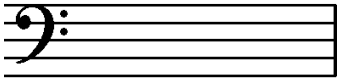

G minor:

e)

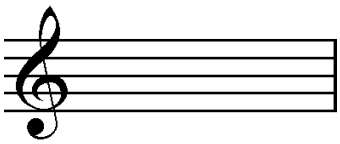

A minor:

INTERVALS

2. Complete the asked interval by adding a note above or below the given one.

a)

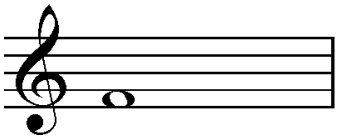

perfect 4th above:

b)

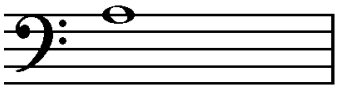

major 6th below:

c)

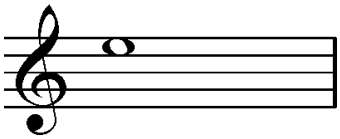

minor 3rd below:

d)

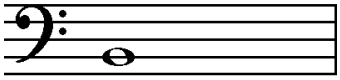

diminished 7th above:

e)

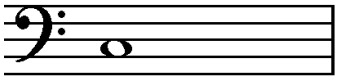

augmented 4th above:

f)

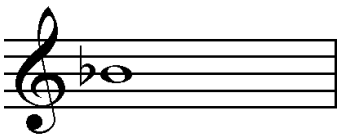

major 3rd below:

CHORD SYMBOLS

3. Circle the correct chord symbol for the given chords:

a)

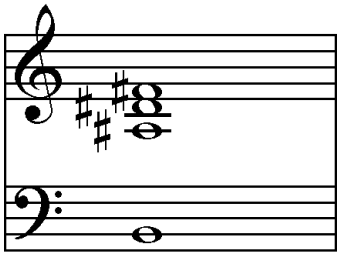

- Bmaj7
- B7
- Bm7
- Bm7(b5)
- B°7

b)

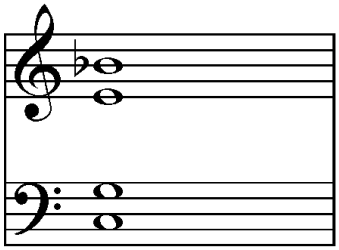

- Cmaj7
- C7
- Cm7
- Cm7(b5)
- C°7

c)

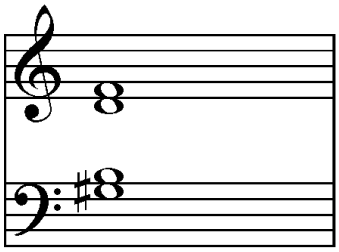

- G#maj7
- G#7
- G#m7
- G#m7(b5)
- G#°7

d)

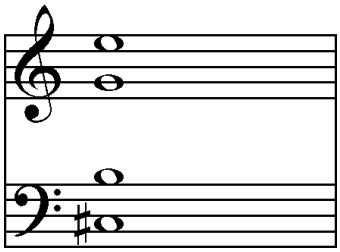

- C#maj7
- C#7
- C#m7
- C#m7(b5)
- C#°7

SCALES (MAJOR & THE 3 MINORS)

4. Write down the asked scales.

a)

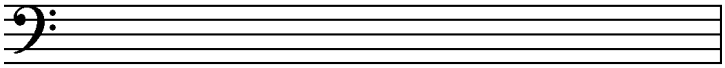

Ab major:

b)

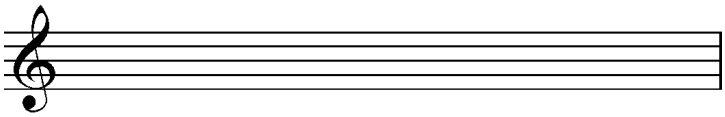

F harmonic minor:

c)

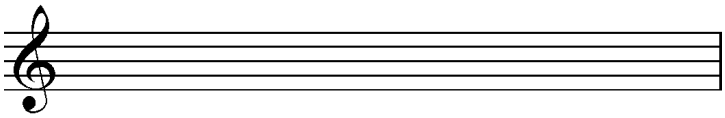

E melodic minor:

d)

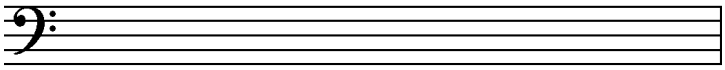

C# natural minor

5. What is the name of the given scales?

a)

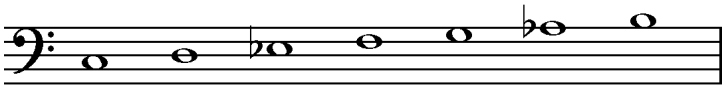

b)

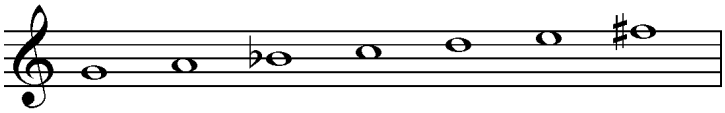

c)

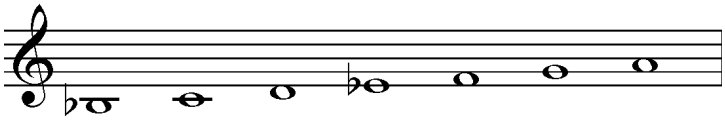

6. Notate the asked triads.

   a)

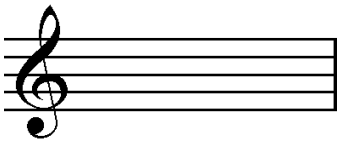

Eb major in 1st inversion:

   b)

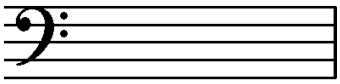

B minor in root position:

   c)

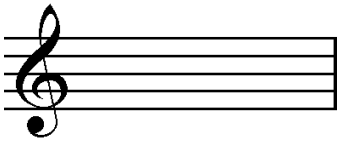

F augmented in root position:

   d)

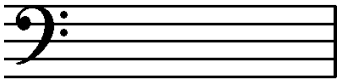

Bb minor in 2nd inversion:

7. Write down the name and inversion of the given triads:

   a)

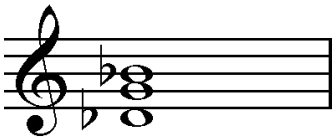

   b)

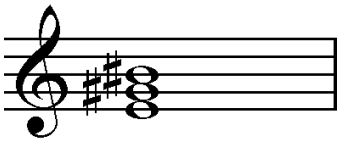

   c)

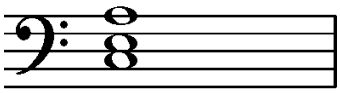

MODES

8. Write down the asked modes:

a)

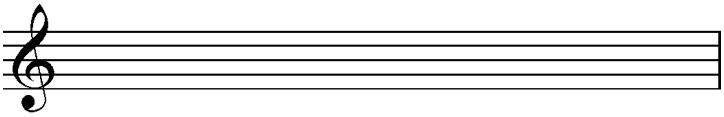

A phrygian:

b)

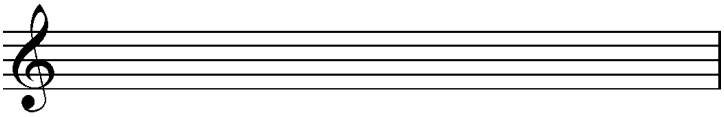

Bb mixolydian:

c)

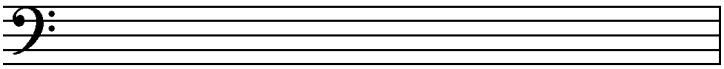

E lydian:

d)

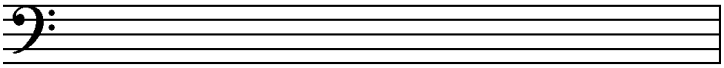

G dorian:

9. Name the given modes:

a)

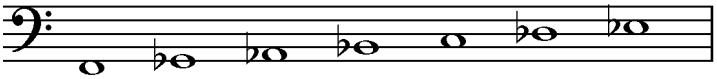

b)

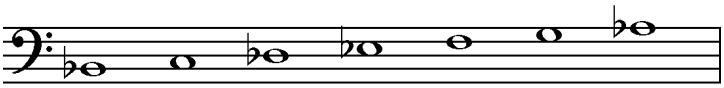

c)

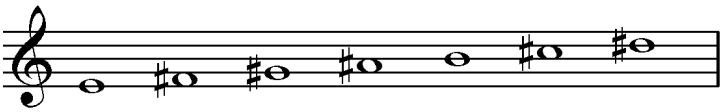